UFSO

SCIENCE OLYMPIAD
AT THE
UNIVERSITY OF FLORIDA

Northern Regional: January 18th, 2020

Anatomy and Physiology C - Image Packet

I. Integumentary System

Labeling: Figure 1.1

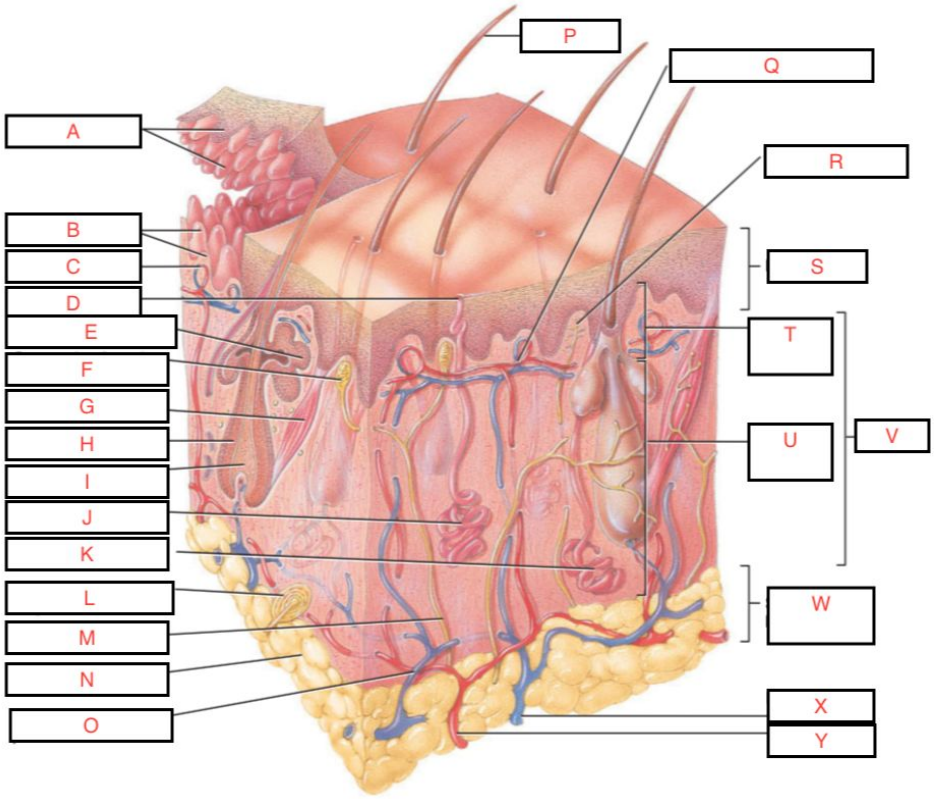

Diagram-based Question: Figure 1.2

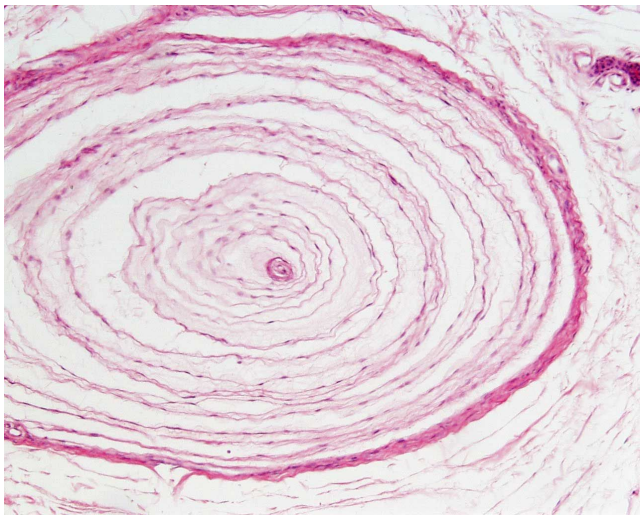

Pathology: Figure 1.3-1.12

1.3

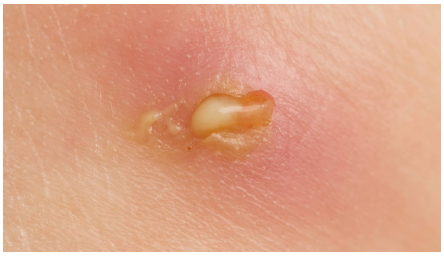

1.4

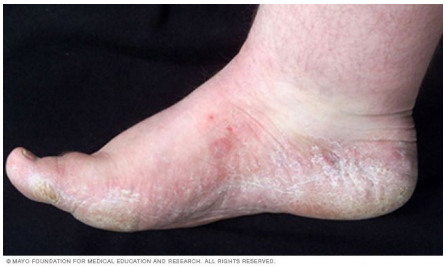

1.5

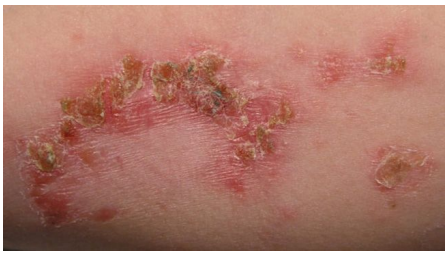

1.6

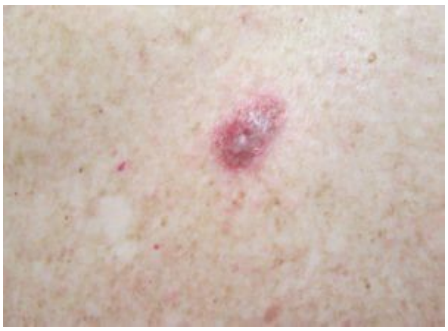

1.7

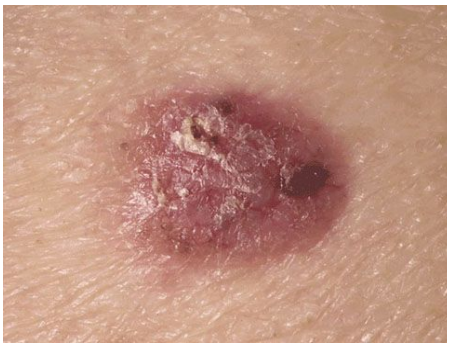

1.8

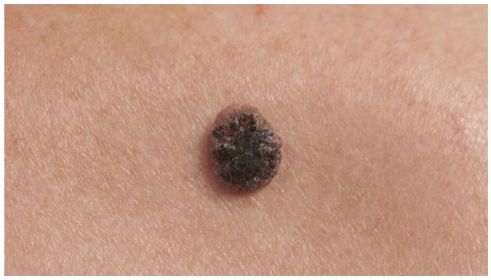

1.9

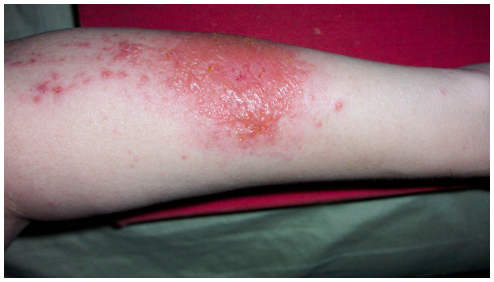

1.10

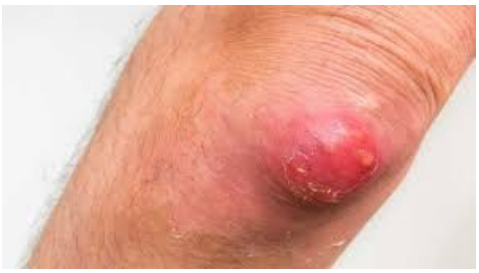

1.11

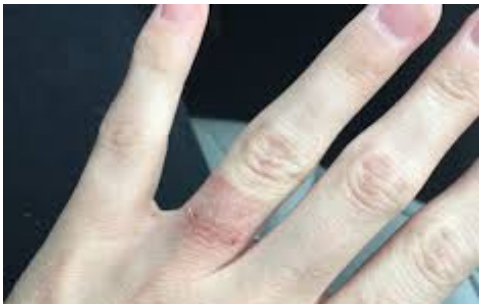

1.12

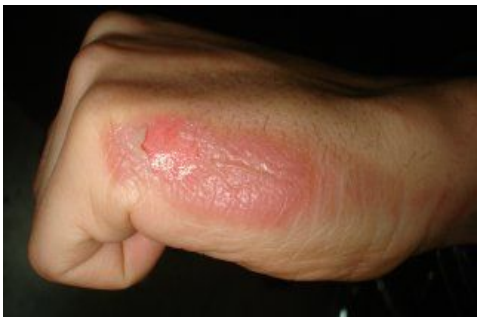

II. Skeletal System

Diagram-based Questions: Figure 2.1

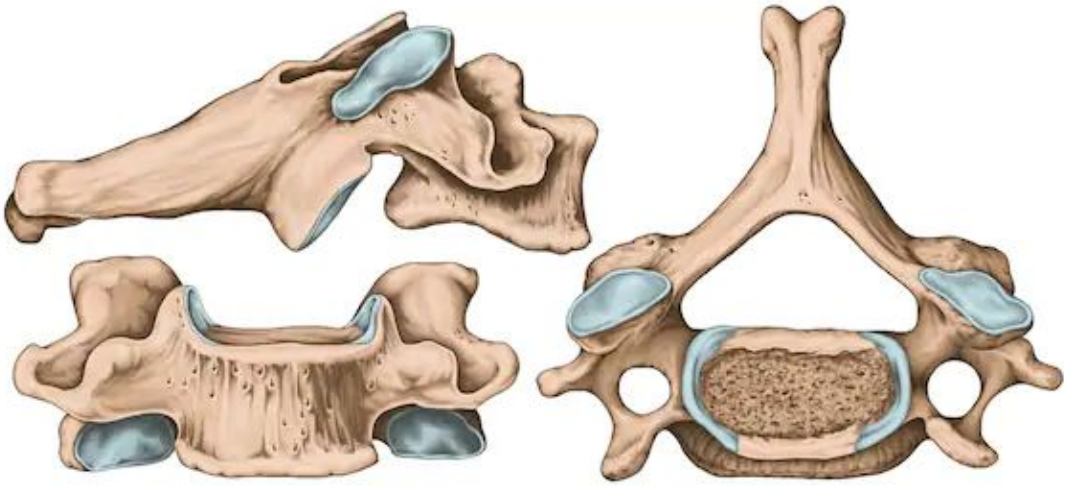

Labeling: Figure 2.2

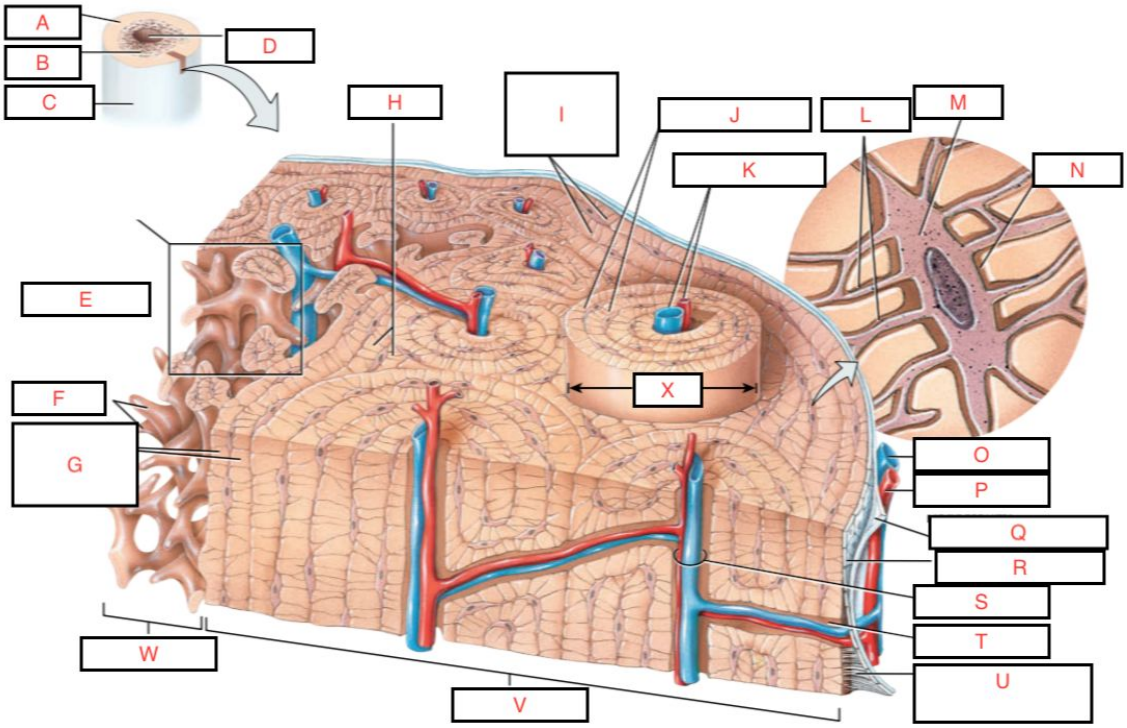

Pathology

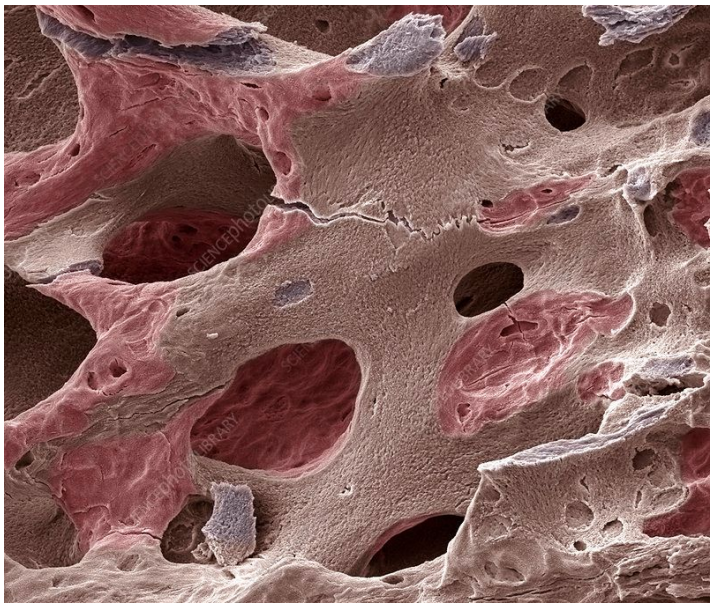

Figure 2.3

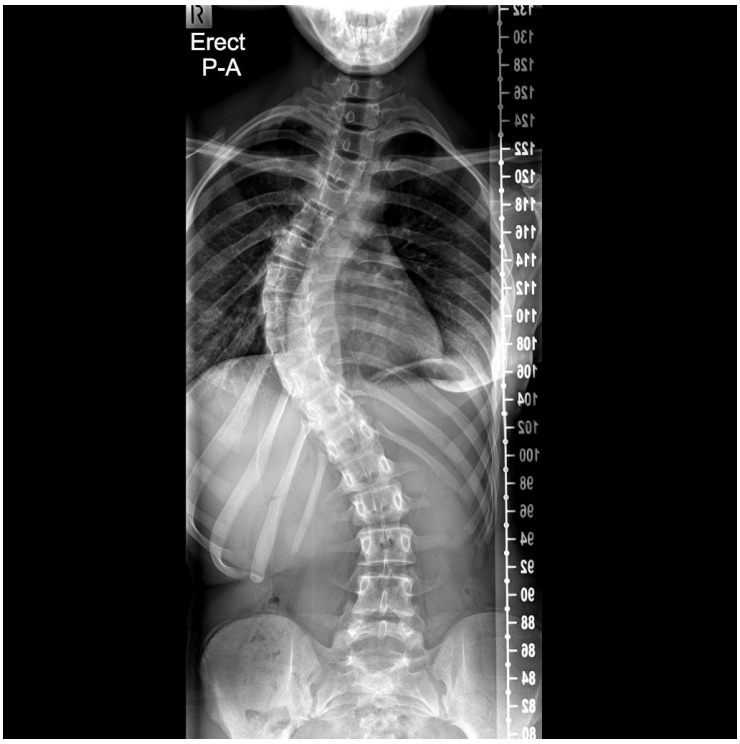

Figure 2.4

III. Muscular System

Labeling: Figure 3.1

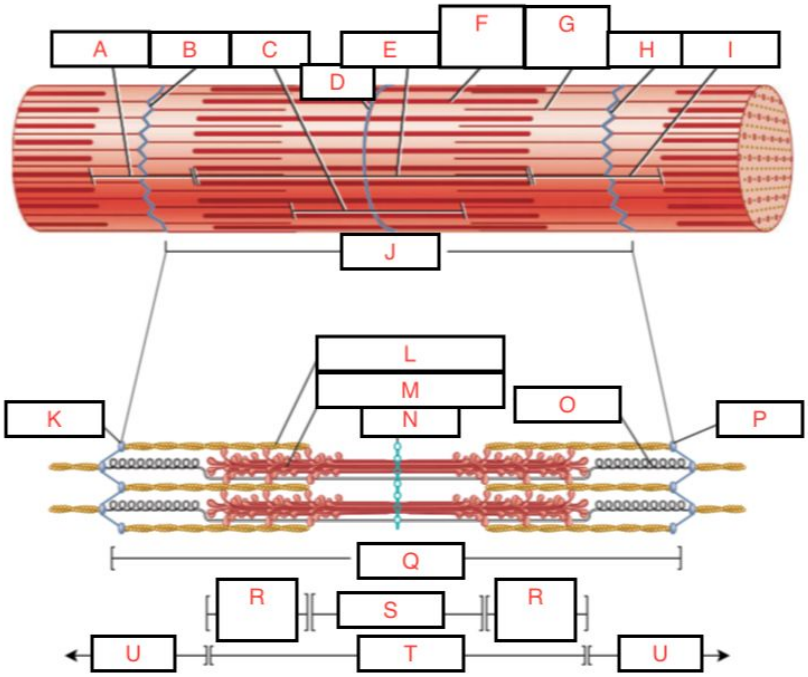

Diagram-based Questions: Figure 3.2

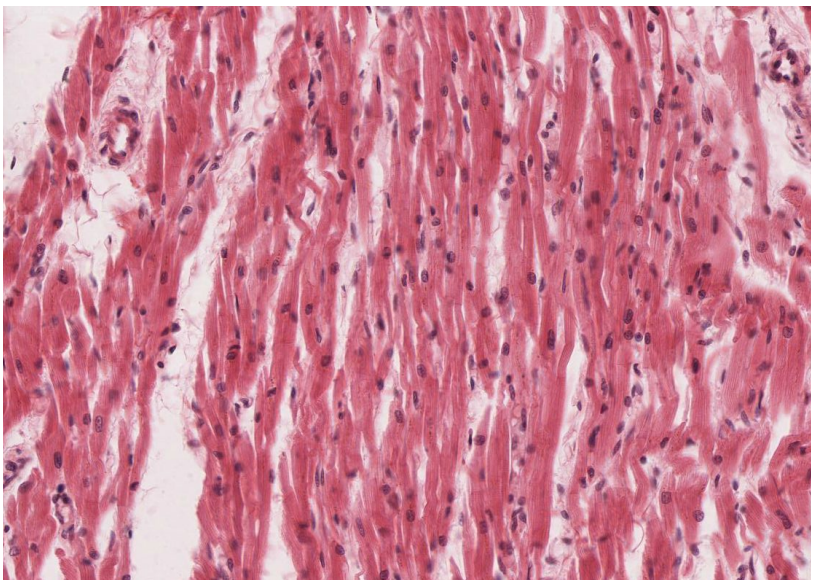