Identification part

1.

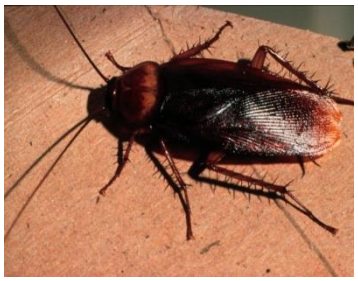

Identify the order

_____

2.

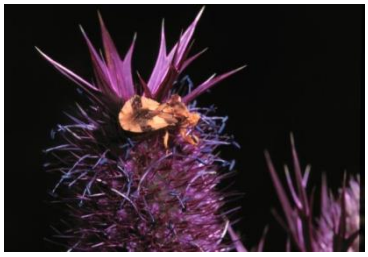

Identify the family

_____

3.

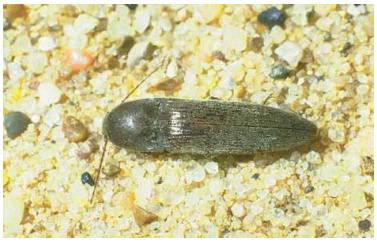

Identify the family

_____

4.

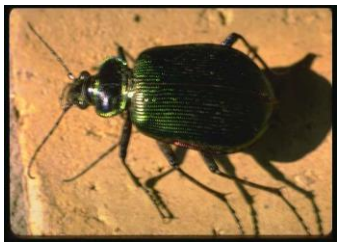

Identify the family

_____

5.

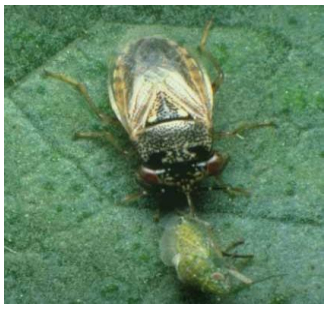

Identify the family

_____

6.

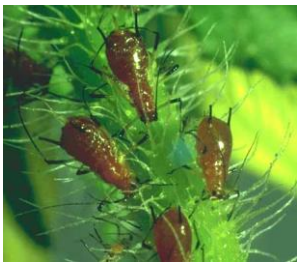

Identify the family

_____

7.

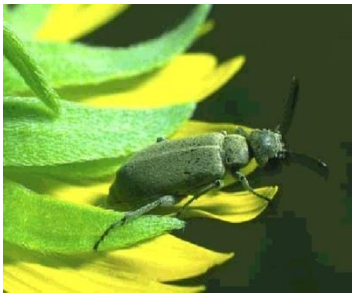

Identify the family

_____

8.

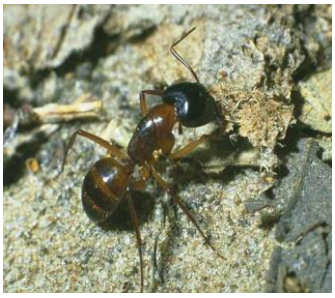

Identify the family

_____

9 .

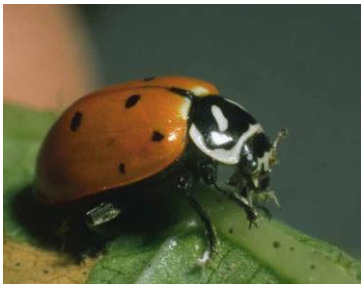

Identify the family

_____

10. Identify the family

_____

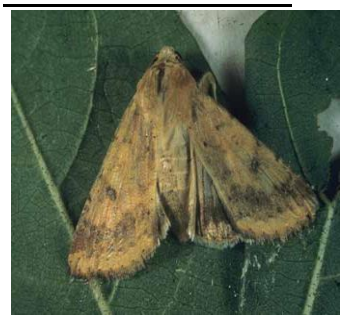

Label the parts of Wing Venation

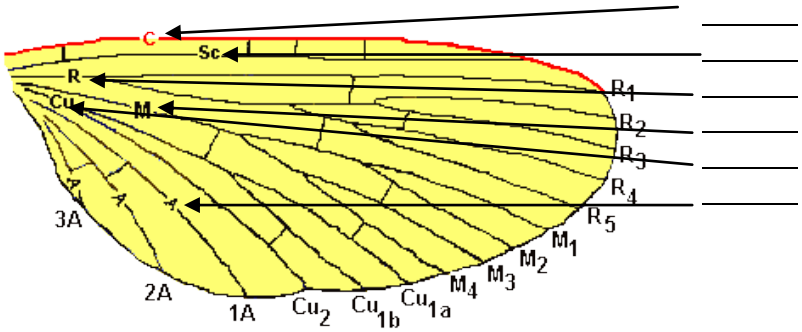

Wing types

Name the wing type	*Appearance*
	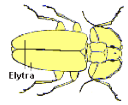
	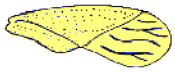
	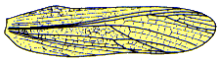
	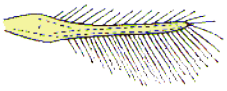
	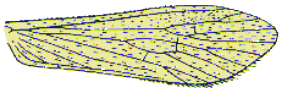
	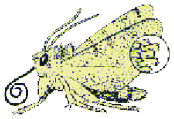

Identify the Pupal Types

Appearance	***Pupal Type***	***Examples***
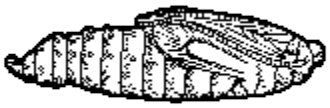		
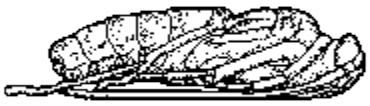		
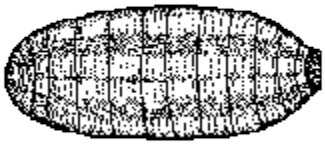		

What body parts develop from each Insect germ layers?

Ectoderm:	
Mesoderm:	
Endoderm:	

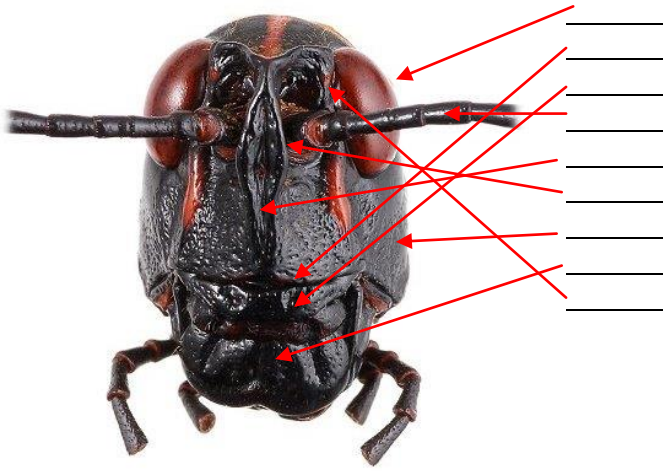

Label the Insect Head parts

_____
_____
_____
_____
_____
_____
_____
_____
_____

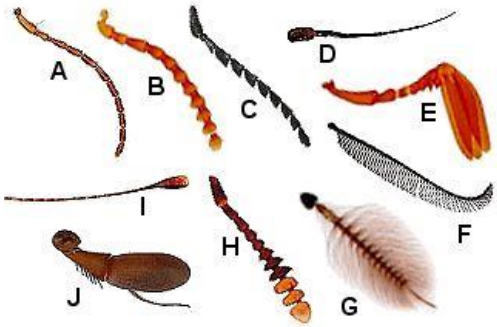

Identify the different Antennae Types

A.
B.
C.
D.
E.
F.
G.
H.
I.
J.